Solve each problem.

1) At the book fair Henry spent $4.75 buying books. He gave the cashier a twenty dollar bill. How much change should he get back?

A. 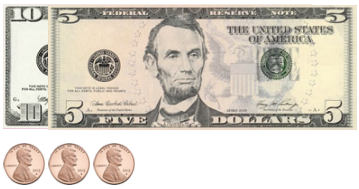

B. 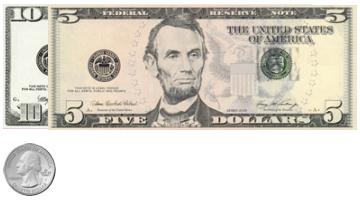

C. 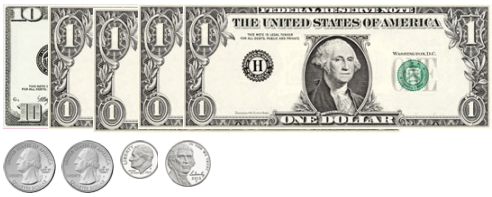

D. 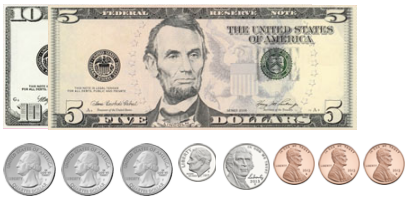

2) Lana bought a new board game for $2.44. She gave the cashier a ten dollar bill. How much change should she get back?

A. 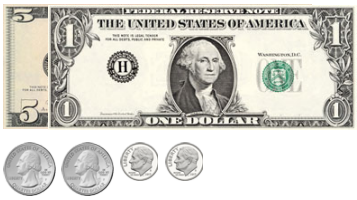

B. 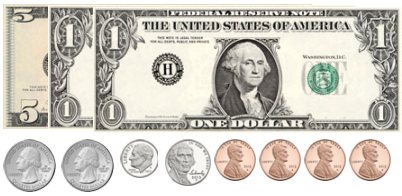

C. 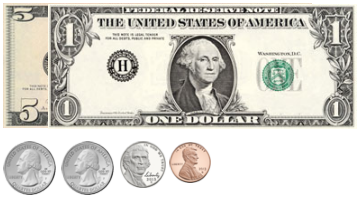

D. 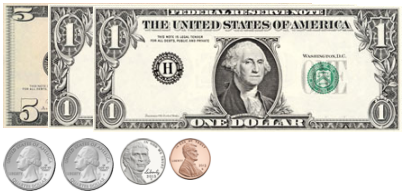

3) Emily spent $2.41 on a movie ticket. She gave the cashier a twenty dollar bill. How much change should she get back?

A. 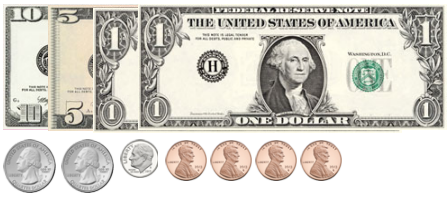

B. 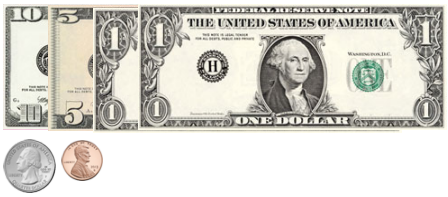

C. 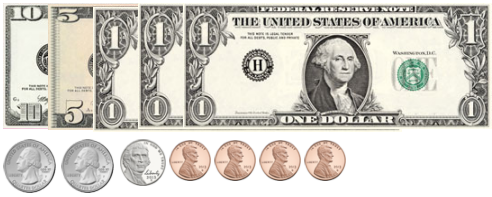

D. 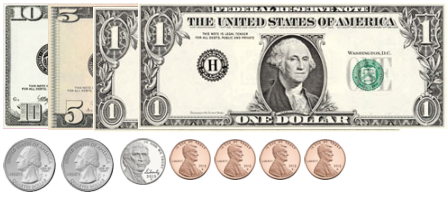

Answers

1. _____

2. _____

3. _____

1-3	67	33	0

Solve each problem.

1) At the book fair Henry spent $4.75 buying books. He gave the cashier a twenty dollar bill. How much change should he get back?

A. 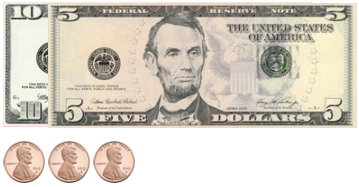

B. 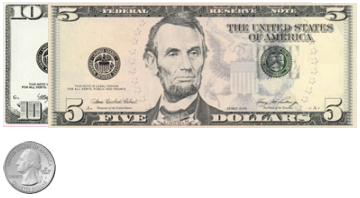

C. 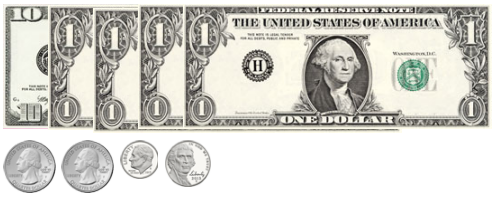

D. 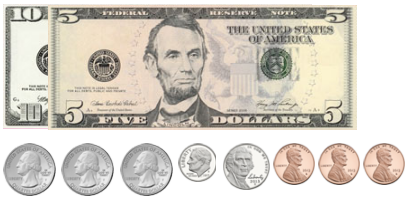

2) Lana bought a new board game for $2.44. She gave the cashier a ten dollar bill. How much change should she get back?

A. 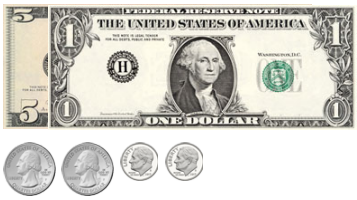

B. 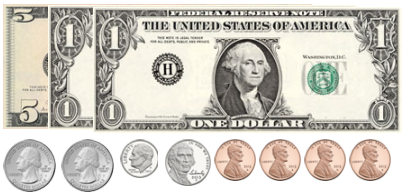

C. 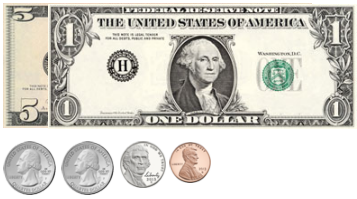

D. 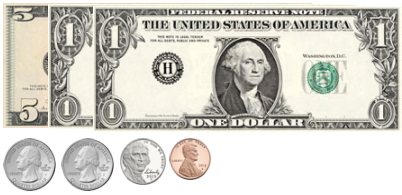

3) Emily spent $2.41 on a movie ticket. She gave the cashier a twenty dollar bill. How much change should she get back?

A. 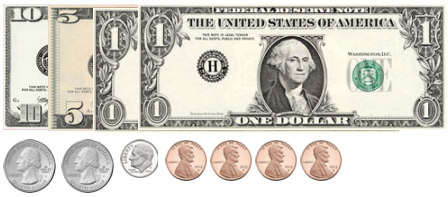

B. 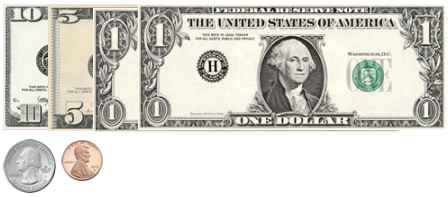

C. 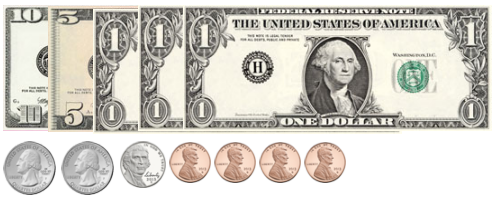

D. 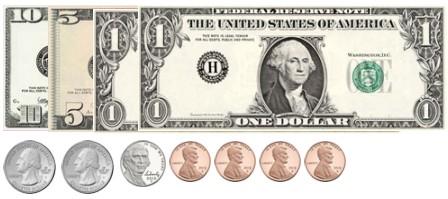

Answers

1. **B**
2. **D**
3. **D**

1-3	67	33	0